Name_____ Date_____

Major, Minor and Perfect Intervals VI

Write the note above the given note which completes the interval.

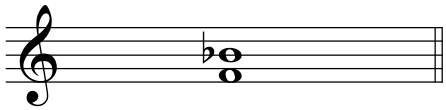

Example

P4

1

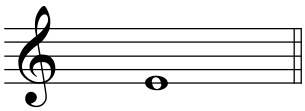

m7

2

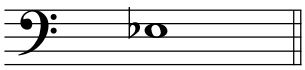

m3

3

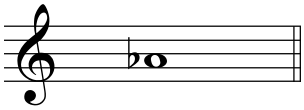

M7

4

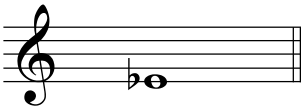

m7

5

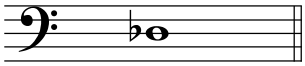

P4

6

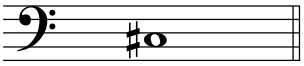

P5

7

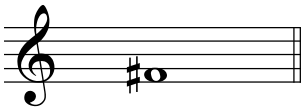

M3

8

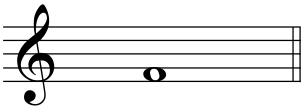

M6

9

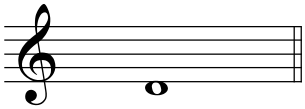

m6

10

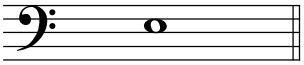

M7

11

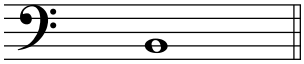

M2

12

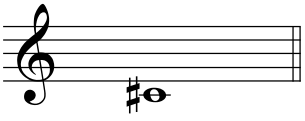

m7

13

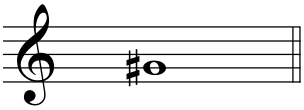

m6

14

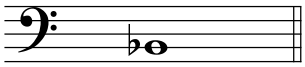

M7

15

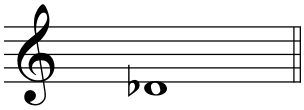

m6

16

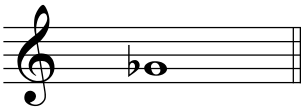

M3

17

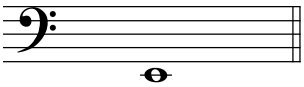

m7

18

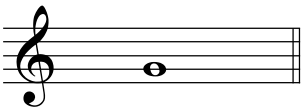

m2

19

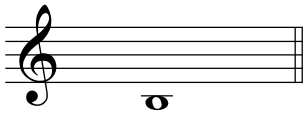

m7

20

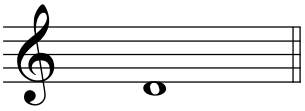

m3

21

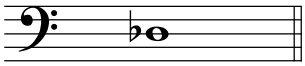

P4

22

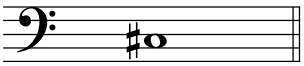

m6

23

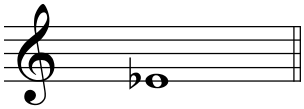

M7

24

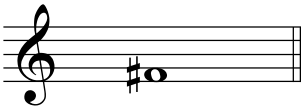

M3

Finale® Worksheets, Copyright © 2009 by MakeMusic, Inc.
MakeMusic grants permission to duplicate this worksheet for non-profit, educational use only, provided each copy includes this copyright notice.
Copies may not be sold or included in any materials offered for sale to the general public.